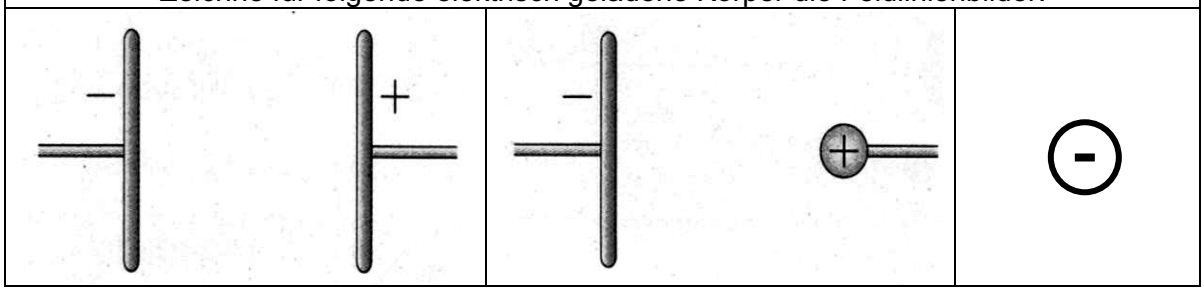

Zeichne für folgende elektrisch geladene Körper die Feldlinienbilder.

Philipp-Melanchthon-Gymnasium Bautzen Physik Kl. 7

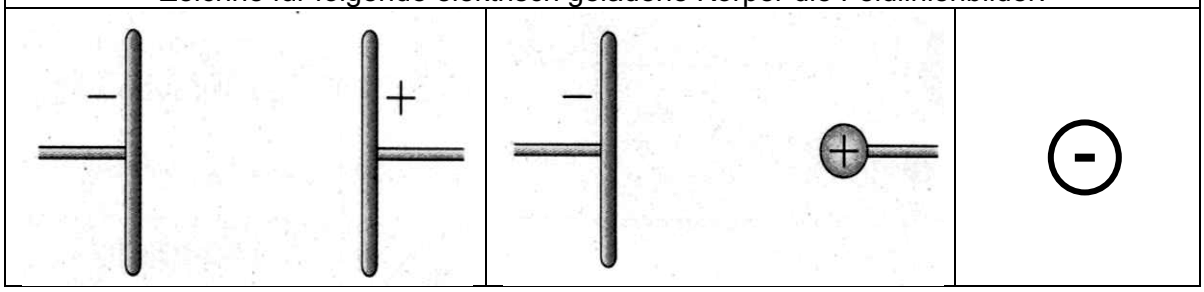

Zeichne für folgende elektrisch geladene Körper die Feldlinienbilder.

Philipp-Melanchthon-Gymnasium Bautzen Physik Kl. 7

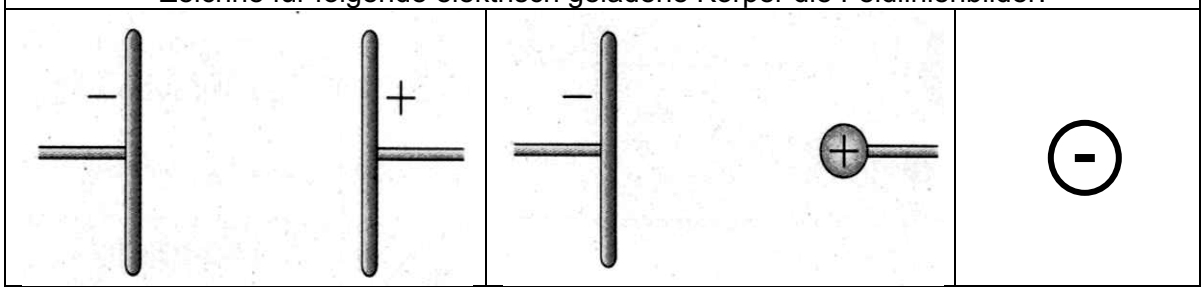

Zeichne für folgende elektrisch geladene Körper die Feldlinienbilder.

Philipp-Melanchthon-Gymnasium Bautzen Physik Kl. 7

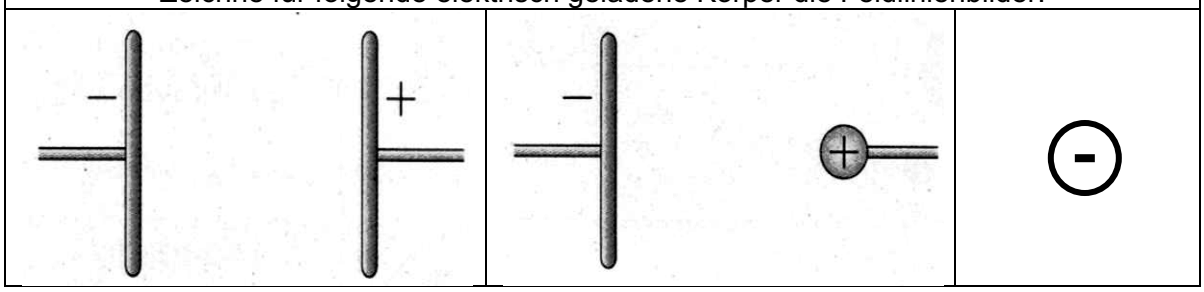

Zeichne für folgende elektrisch geladene Körper die Feldlinienbilder.

Philipp-Melanchthon-Gymnasium Bautzen Physik Kl. 7

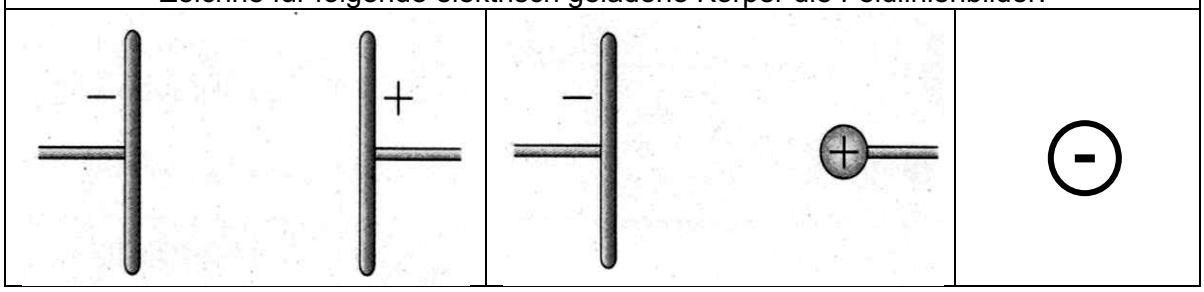

Zeichne für folgende elektrisch geladene Körper die Feldlinienbilder.